Maintenance and Operations Engineering Technician – Electrical pathway

Practice Knowledge Assessment – paper A

Forename (s)	
Surname (s)	
Date	

Duration: 45 minutes

Instructions

- Use black or blue ink or black ball-point pen
- Fill in the boxes at the top of this page
- There are 30 questions, you should attempt all of them
- Mark your answer with an ☒ - if you wish to change your answer please put a line through ☒ and re-select with another ☒
- Only one answer per question allowed

Sample:

London is the capital of….

Example Question		
London is the capital of…		
Possible answers		**Answer**
a)	Wales	**X**
b)	Scotland	
c)	Northern Ireland	
d)	England	**X**

© 2020 Energy & Utility Skills Group

Advice

- Do not spend too long on one question
- Read all questions thoroughly before starting your examination
- Mobile phones and watches must not be taken into the examination room.
- The examination must be conducted under examination conditions
- Cheating: you will be asked to leave the examination room and will be classified an automatic fail and referred to your employer

Do not turn over the page until the invigilator instructs you to.

© 2020 Energy & Utility Skills Group

(A) First principles relating to the operation and maintenance of appropriate plant and equipment (7 Questions)

Question 01			
On what type of installation would you fit this design of washer?			
Possible answers		**Answer**	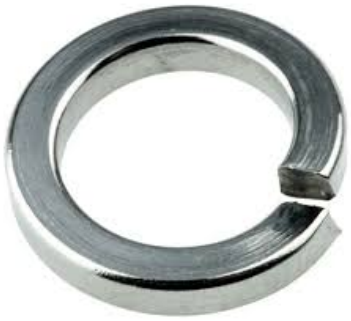
a)	High corrosion		
b)	High temperature		
c)	High vibration		
d)	High pressure		

Question 02		
Maximum and/or minimum values that are permitted for specific maintenance operations are commonly described as:		
Possible answers		**Answer**
a)	Factors of safety	
b)	Rules of thumb	
c)	Margins	
d)	Tolerances	

Question 03		
Which statement is correct? Safety critical equipment should be maintained ….		
Possible answers		**Answer**
a)	every twelve months	
b)	more frequently than non safety critical equipment	
c)	less frequently than non safety critical equipment	
d)	at the same period as safety non-critical equipment	

© 2020 Energy & Utility Skills Group

Question 04		
Which statement best describes what is meant by the terminology “specification”?		
Possible answers		**Answer**
a)	The capacity to endure continuous force	
b)	The standard when measured against another object of similar design	
c)	Detailed description of the design and materials of an object	
d)	The specified point beyond which certification is invalid	

Question 05		
What type of maintenance is applied when something stops working?		
Possible answers		**Answer**
a)	Planned	
b)	Preventative	
c)	Corrective	
d)	Shutdown	

Question 06		
What do the initials IP followed by 2 numbers refer to when seen on a piece of equipment?		
Possible answers		**Answer**
a)	Internal pressure	
b)	Integrity protection	
c)	Ingress protection	
d)	Increased pressure	

© 2020 Energy & Utility Skills Group

Question 07		
Which of the following is commonly classed as safety critical?		
Possible answers		**Answer**
a)	Control valve	
b)	Fuse	
c)	Steam trap	
d)	Drain valve	

(B) Relevant industry health and safety standards, regulations, and environmental and regulatory requirements (9 Questions)

Question 08		
What does the coloured tag on a piece of rigging equipment mean?		
Possible answers		**Answer**
a)	Certification period	
b)	Safe working load	
c)	Maximum working load	
d)	Safe to use	

Question 09		
When seen on site, what does a green safety sign signify?		
Possible answers		**Answer**
a)	Mandatory	
b)	Prohibited	
c)	Information	
d)	Warning	

© 2020 Energy & Utility Skills Group

Question 10		
What document should be fixed to a scaffold before you use it?		
Possible answers		**Answer**
a)	Risk assessment	
b)	Safety certificate	
c)	Approved Scafftag	
d)	Permit to work	

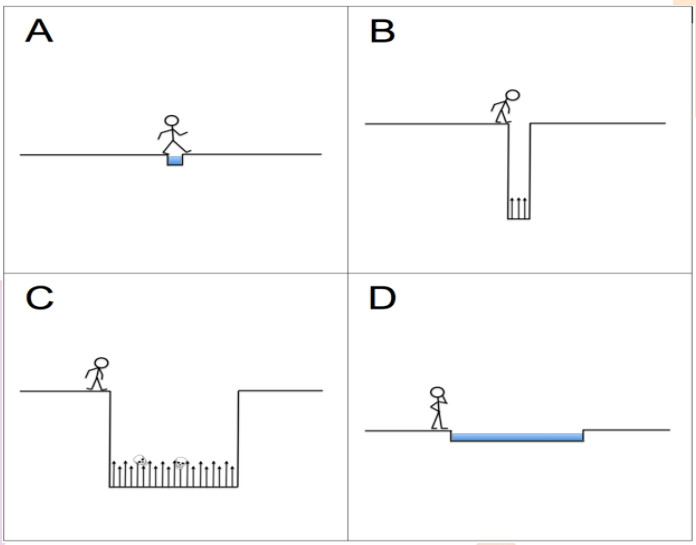

Question 11		
Looking at the image provided and taking into consideration risk, which task would you say is low probability and low in impact?		

Possible answers		Answer
a)	A	
b)	B	
c)	C	
d)	D	

© 2020 Energy & Utility Skills Group

Question 12		
When personal protection equipment is identified on the work control document, which of the following statements is correct?		
Possible answers		**Answer**
a)	PPE is recommended	
b)	PPE is available	
c)	PPE is good practice	
d)	PPE is mandatory	

Question 13		
In accordance with HSE regulations, how would you know if a substance was regarded as hazardous?		
Possible answers		**Answer**
a)	The container will be coloured red	
b)	It will be contained in a glass receptacle	
c)	It will have a label identifying the hazard	
d)	It will give off a strong odour	

Question 14		
According to the Confined Space Regulations 1997, which of the following locations is not regarded as a confined space?		
Possible answers		**Answer**
a)	Storage tank	
b)	Termination cabinet	
c)	Floor void	
d)	Pipe trench	

© 2020 Energy & Utility Skills Group

Question 15		
In accordance with HSE guidelines, isolations can only be applied by ….		
Possible answers		**Answer**
a)	Lead technicians	
b)	Training and authorised people	
c)	skilled people	
d)	experienced people	

Question 16		
Which of the following manual handling statements is true?		
Possible answers		**Answer**
a)	Correct manual handling prevents all accidents	
b)	Correct manual handling prevents damage to equipment	
c)	Correct manual handling reduces the risk of human injury	
d)	Correct manual handling should only be applied in the workplace	

© 2020 Energy & Utility Skills Group

(C) Maintenance and operational practices, processes and procedures covering a range of plant and equipment (5 Questions)

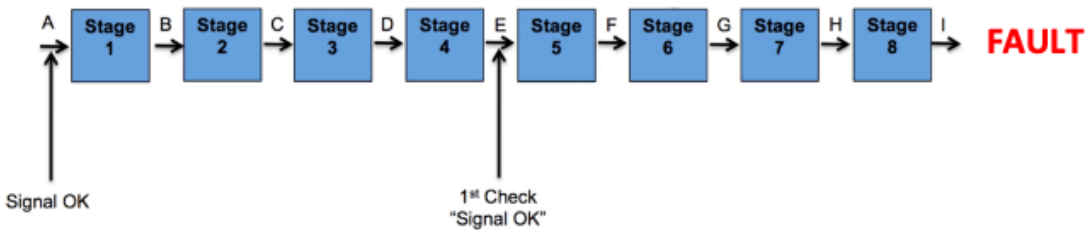

Question 17
Using the half split principal and referring to image below, at which position should you make the next check when fault finding?

Possible answers		**Answer**
a)	Point C	
b)	Point F	
c)	Point G	
d)	Point I	

Question 18
What regulation provides guidance on the use of handheld tools?

Possible answers		**Answer**
a)	PUWER	
b)	COMAH	
c)	LOLER	
d)	COSHH	

© 2020 Energy & Utility Skills Group

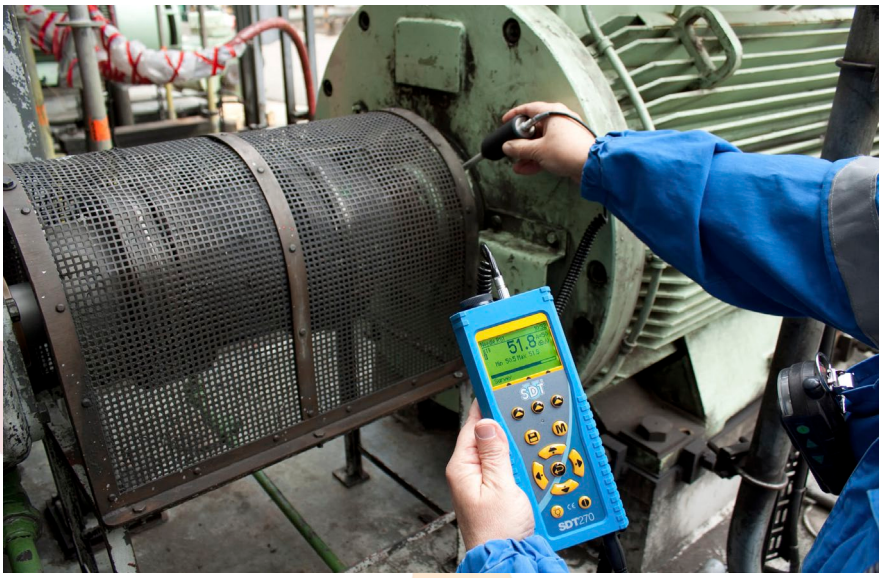

Question 19
What is being measured in this image?

Possible answers		Answer
a)	Temperature	
b)	Vibration	
c)	Pressure	
d)	Speed	

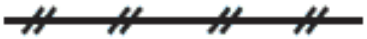

Question 20
When seen on a British Standard convention drawing, what does this symbol represent?

Possible answers		Answer
a)	Electrical signal	
b)	Pneumatic line	
c)	Hydraulic line	
d)	Instrument signal	

© 2020 Energy & Utility Skills Group

Question 21		
What type of maintenance can be applied to check the long-term performance of equipment to identify problems before they occur?		
Possible answers		**Answer**
a)	Preventative	
b)	Risk based	
c)	Condition based	
d)	Corrective	

(D) The relevant engineering theories and principles relative to their occupation (9 Questions)

Question 22		
Ohmn's law can be expressed as ..		
Possible answers		**Answer**
a)	V = I + R	
b)	V = I ÷ R	
c)	V = I x R	
d)	V = I – R	

Question 23		
Which of the following hazardous conditions would arise if a loose electrical connection existed on the terminal?		
Possible answers		**Answer**
a)	Decrease in temperature	
b)	Increase in corrosion	
c)	Increase in temperature	
d)	Increase in noise	

© 2020 Energy & Utility Skills Group

Question 24		
What is the name given to the process of routinely inspecting electrical appliances?		
Possible answers		**Answer**
a)	PAT testing	
b)	Resistance testing	
c)	Planned maintenance	
d)	Breakdown maintenance	

Question 25		
What device is created when an insulated wire in an electrical circuit is wrapped around an iron core?		
Possible answers		**Answer**
a)	Electromagnet	
b)	Magnet	
c)	Generator	
d)	Motor	

Question 26		
When seen on the label of a piece of electrical equipment what does the term “d” refer to?		
CE 0477 Ex II 2 G Ex d IIC T4 Gb		
Possible answers		**Answer**
a)	Temperature group	
b)	Type of protection	
c)	Gas group	
d)	Explosion protection	

© 2020 Energy & Utility Skills Group

Question 27		
Following maintenance on a distribution board, how should you re-instate the circuit?		
Possible answers		**Answer**
a)	By leaving all outgoing circuits on	
b)	Leave all outgoing circuits off until asked to re-instate them	
c)	By switching all outgoing circuits back on at the same time	
d)	By switching all outgoing circuits back on one at a time	

Question 28		
Two waves of the same frequency have opposite phase when the phase angle between them is:		
Possible answers		**Answer**
a)	180°	
b)	360°	
c)	90°	
d)	0°	

Question 29		
What hidden hazard can a capacitor have?		
Possible answers		**Answer**
a)	Sharp edges	
b)	Stored energy	
c)	Spring under tension	
d)	Trapped pressure	

© 2020 Energy & Utility Skills Group

Question 30		
What colour is a 13 amp fuse in accordance with British Standards?		
Possible answers		**Answer**
a)	Green	
b)	Brown	
c)	Red	
d)	Yellow	

© 2020 Energy & Utility Skills Group

End of Practice Knowledge Assessment
Practice Knowledge Assessment

Answer scheme

Question	Answer	Question	Answer
1	C	16	C
2	D	17	C
3	B	18	A
4	C	19	B
5	C	20	B
6	C	21	C
7	B	22	C
8	A	23	C
9	C	24	A
10	C	25	A
11	A	26	B
12	D	27	D
13	C	28	A
14	B	29	B
15	B	30	B

© 2020 Energy & Utility Skills Group